GLI AMICI DEL 5

QUALI NUMERI SE SOMMATI FORMANO IL NUMERO 5?

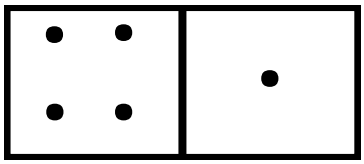

perchè .....

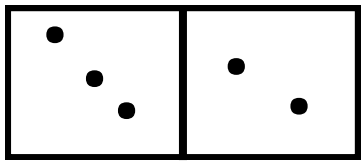

perchè .....

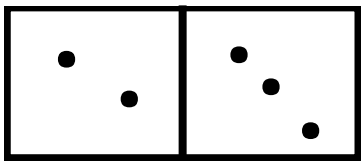

perchè .....

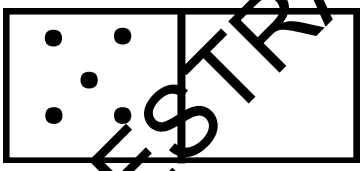

perchè .....

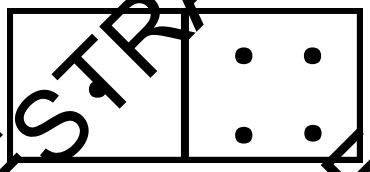

perchè .....

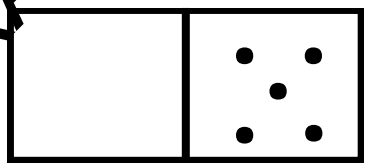

perchè .....

COLORA SOLO LE SOMME CHE SONO UGUALI A 5

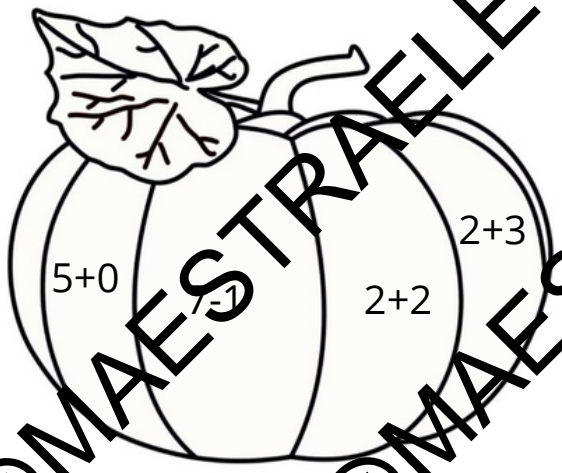

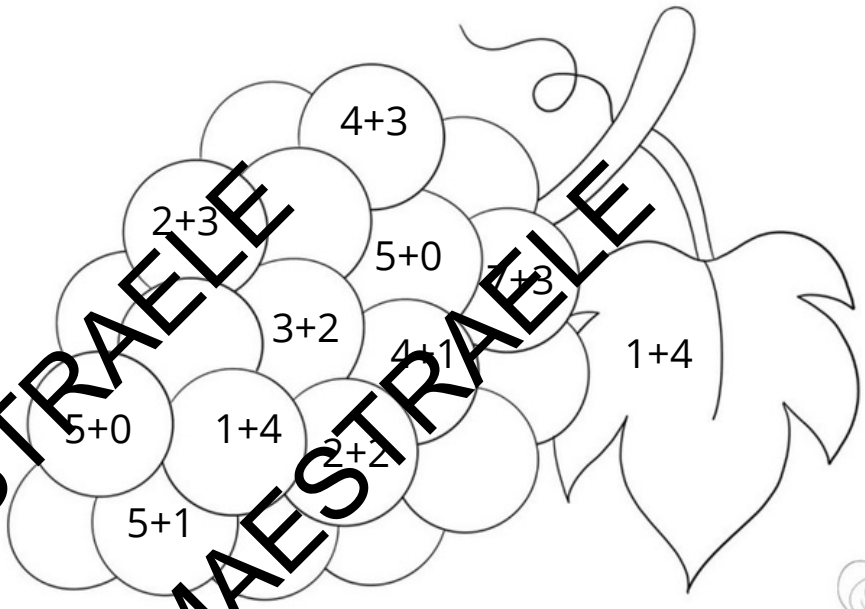

@MAESTRAELE

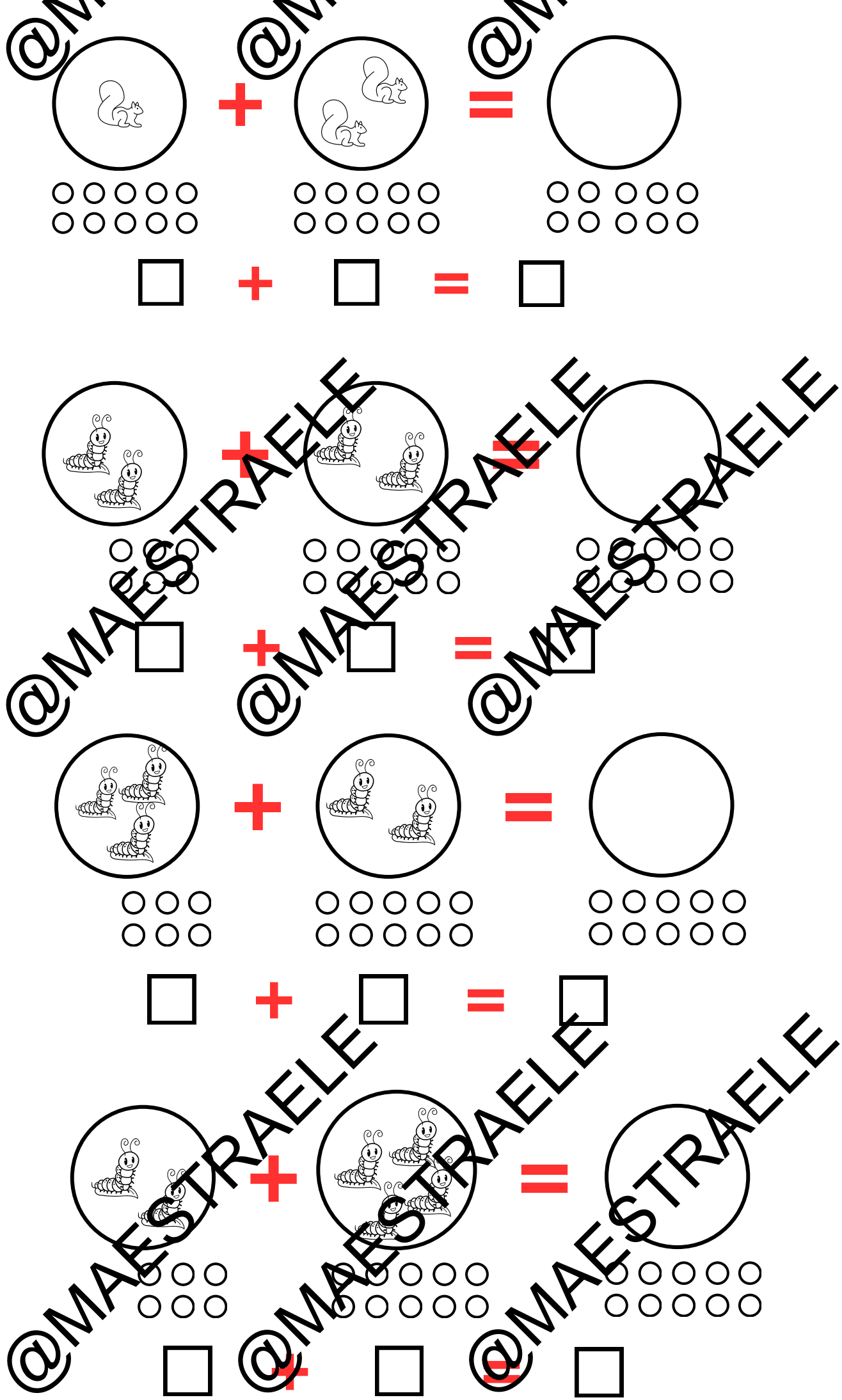

@MAESTRAELE

COLORA SOLO LE CALZE CON LA SOMMA UGUALE A 4

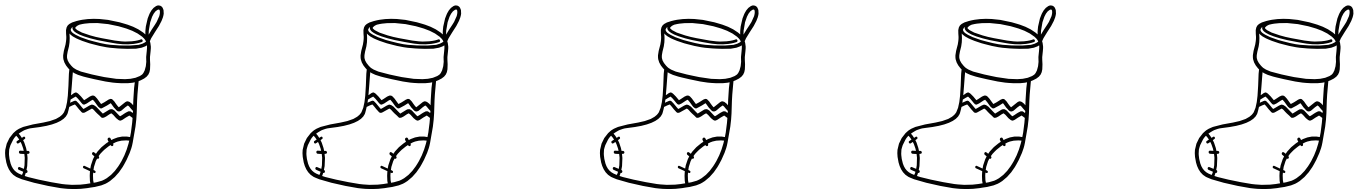

2 + 2 1+4 3+1 4+0 1+1

COLORA SOLO LE CANDELE CON LA SOMMA UGUALE A 5

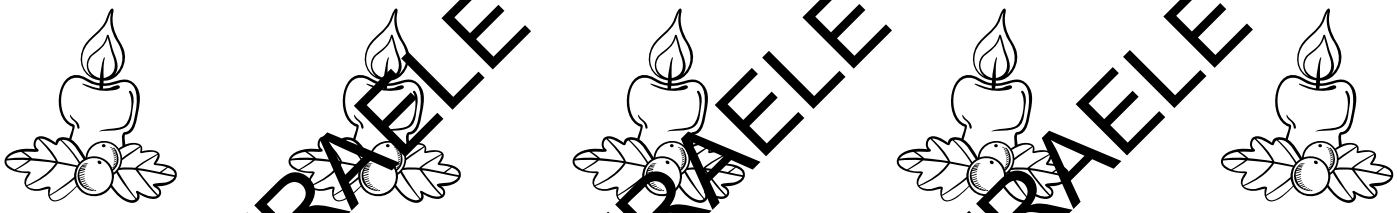

2+3 1+4 1+2 2+2 5+0

COLORA SOLO LE PALLINE CON LA SOMMA UGUALE A 6

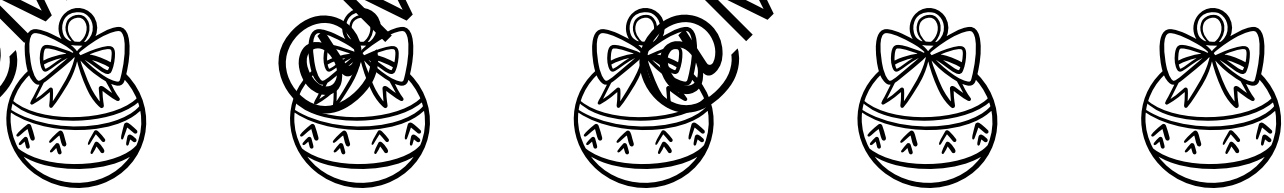

2+3 4+2 3+1 6+0 3+2

ESEGUI LE OPERAZIONI IN RIGA COME SUL QUADERNO

2 + 2 = ○ ○ ○ ○ ○ ○ ○ ○ ○ ○

3 + 2 = ○ ○ ○ ○ ○ ○ ○ ○ ○ ○

5+1 = ○ ○ ○ ○ ○ ○ ○ ○ ○ ○

4+1= ○ ○ ○ ○ ○ ○ ○ ○ ○ ○

@MAESTRAELE

INSERISCI I NUMERI NELL'ABACO

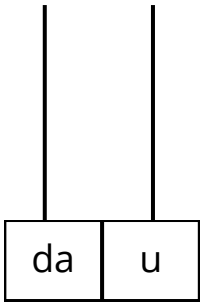

5

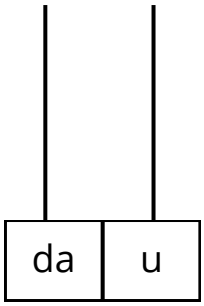

4

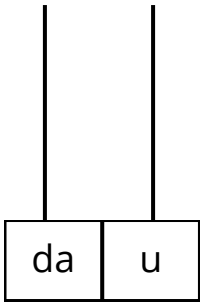

7

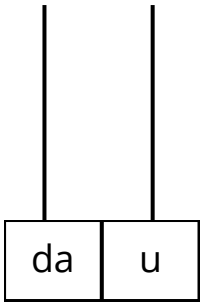

8

ESEGUI LE OPERAZIONI SULL'ABACO. SEGUI L'ESEMPIO.

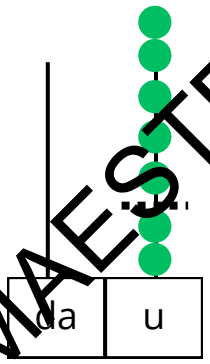

2 + 5 = 7

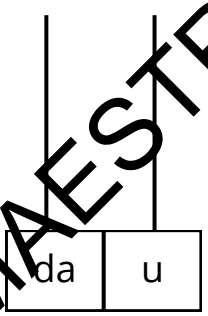

1+4=___

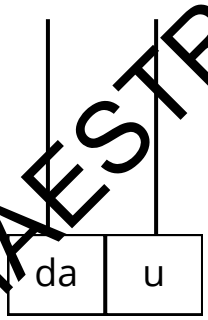

6+1=___

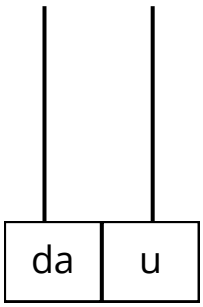

3+5=__

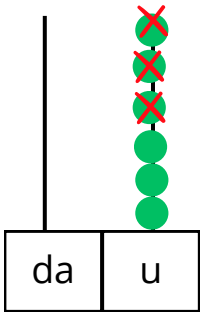

ESEGUI LE OPERAZIONI SULL'ABACO. SEGUI L'ESEMPIO

6 - 3 = __

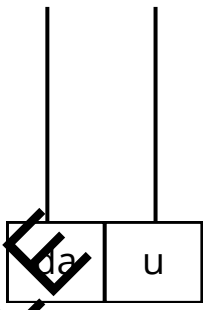

5 - 1 = __

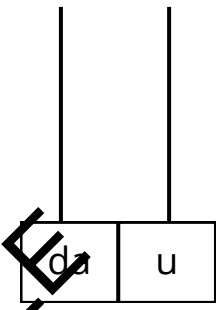

7 - 4 = __

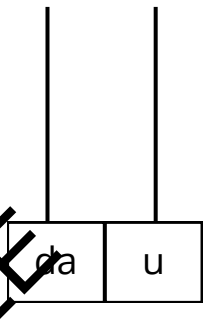

6 - 2 = ___

CONTA CON LE DITA O A MENTE E COLLEGA LE OPERAZIONI AL RISULTATO GIUSTO.

4 +1=	5 + 2 =	3 + 3 =	4 + 4 =
7	6	5	8

@MAESTRAELE