NUMERI AMICI DI 10

COMPLETA CORRETTAMENTE LE ADDIZIONI

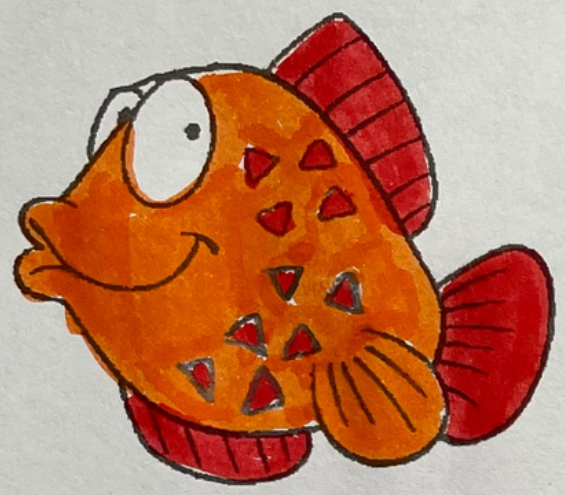

4 + 6 = 10

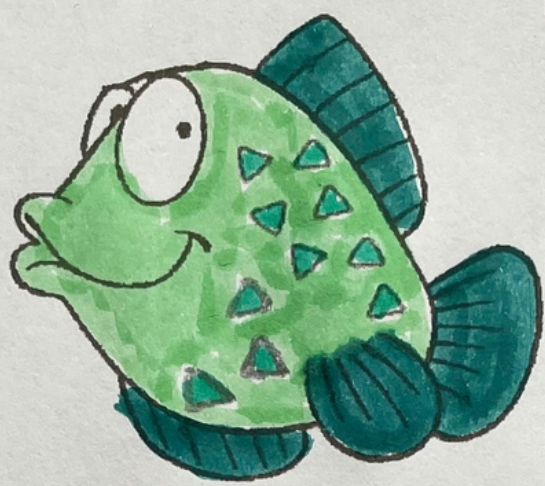

7 + 3 = 10

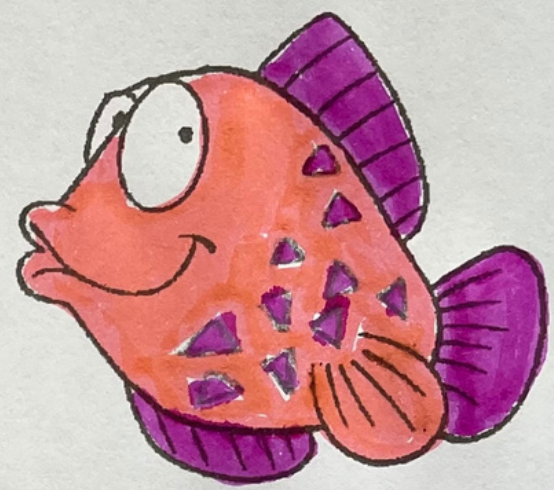

2 + 8 = 10

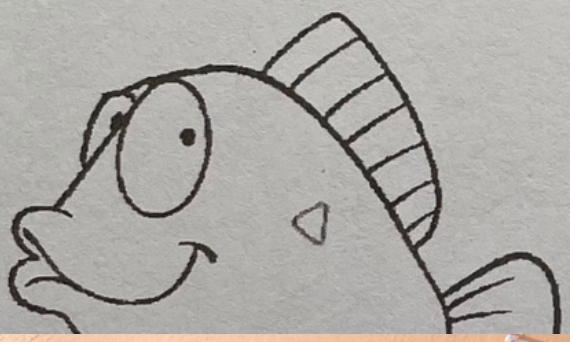

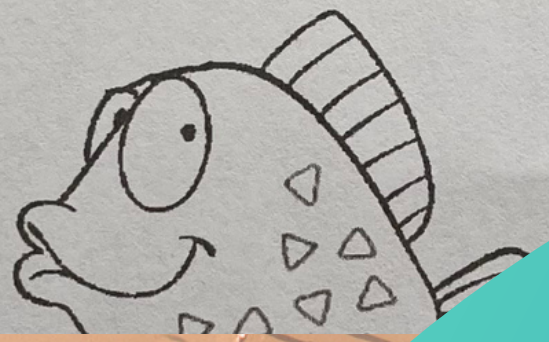

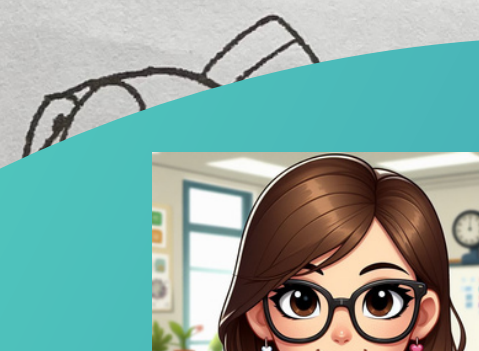

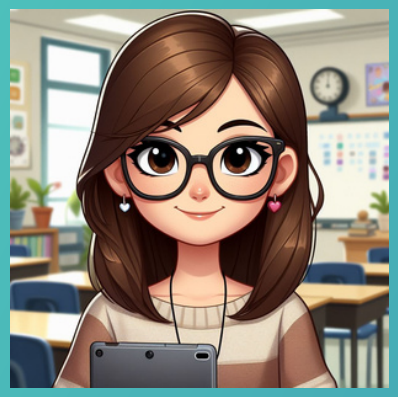

MAESTRA ANNALISA